All You Want to PRINT

MERMAID COUNTING WORKSHEET

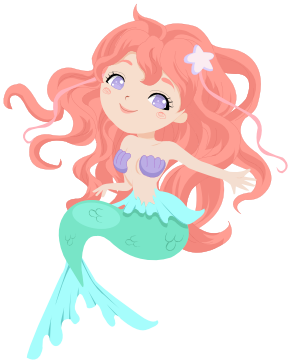

Count and circle the correct number

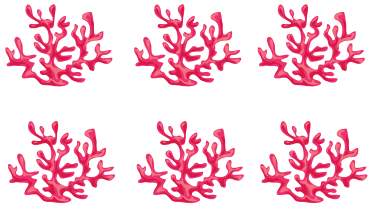 5 6 8	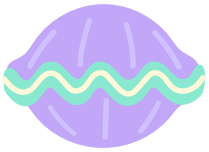 2 1 3
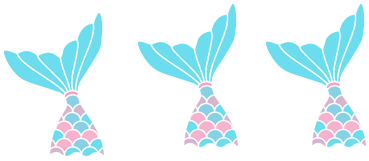 4 2 3	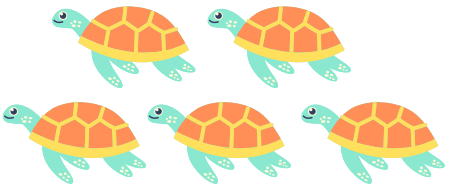 5 6 7
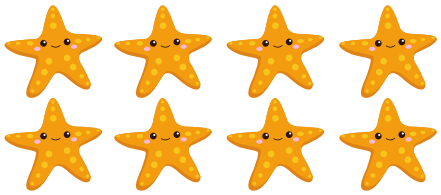 5 8 6	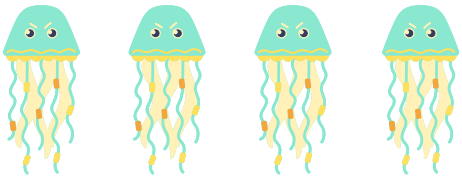 4 2 6
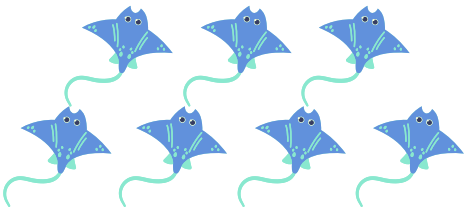 6 7 9	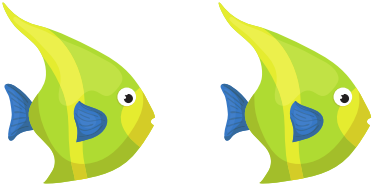 3 4 2

All You Want to PRINT

MERMAID COUNTING WORKSHEET

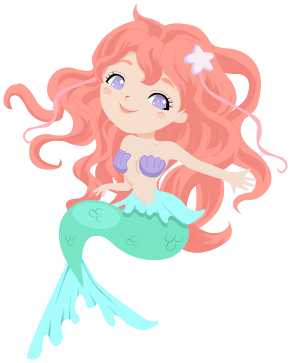

Count and circle the correct number

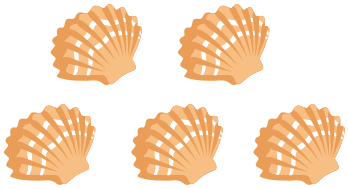 6 2 5	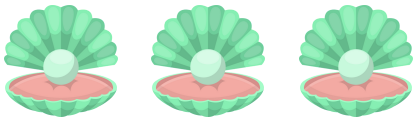 2 3 4
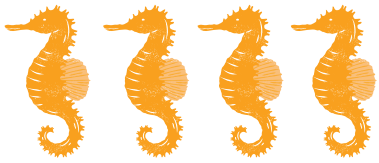 4 5 3	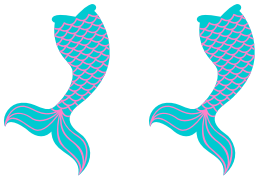 1 2 3
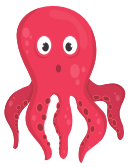 0 2 1	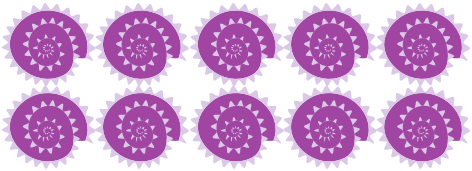 8 6 10
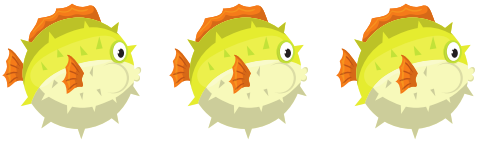 2 4 3	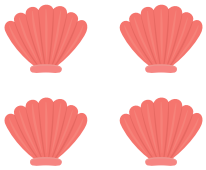 4 6 3